201. Choose the related word/letters/number from the given alternatives.

Tamil Nadu : Chennai : Manipur : ?

A. Imphal B. Aizwal

C. Itanagar D. Dispur

Ans. A.

202. Choose the related word/letters/number from the given alternatives.

CD : 916 : : ? : 100144

A. HG B. MO

C. RS D. JL

Ans. D.

203. Choose the related word/letters/number from the given alternatives.

RARE : ERAR : ROCKET : ?

A. TKEROC B. TEKRCO

C. TEKROC D. TEKCOR

Ans. D.

204. Choose the related word/letters/number from the given alternatives.

19 : 6859 : : 21 : ?

A. 9291 B. 9281

C. 9261 D. 9200

Ans. C.

205. Choose the odd word/letters/number/ number pair from the alternatives.

A. Jawaharlal Nehru

B. Manmohan Singh

C. Lal Bahadur Shastri

D. Rajender Prasad

Ans. D.

206. Choose the odd word/letters/number/ number pair from the alternatives.

A. ABC B. MNO

C. DEF D. QRT

Ans. D.

207. Choose the odd word/letters/number/ number pair from the alternatives.

A. 6260 B. 8411

C. 9413 D. 5612

Ans. C.

208. Choose the odd word/letters/number/ number pair from the alternatives.

A. 926 B. 122

C. 225 D. 491

Ans. C.

209. A series is given with one term missing. Choose the correct alternative from the given ones that will complete the series.

Boxing, Tennis, Doubles, Volleyball, ?

A. Cricket B. Chess

C. Basket Ball D. Badminton

Ans. A.

210. A series is given with one term missing. Choose the correct alternative from the given ones that will complete the series.

BD, HJ, NP, ?

A. TU B. TV

C. ST D. SU

Ans. B.

211. A series is given with one term missing. Choose the correct alternatives from the given ones that will complete the series.

AB, GH, MN, ST, ?0

A. UT B. XY

C. ZY D. YZ

Ans. A.

212. A series is given with one term missing. Choose the correct alternatives from the given ones that will complete the series.

12, 60, 240, 720, ?

A. 1440 B. 1420

C. 1400 D. 1480

Ans. A.

213. In the following question, two statements are given each followed by two conclusions I and II. You have to consider the statements to be true even if they seem to be at variance from commonly non facts. You have to decide which of the given conclusions, if any, follow from the given statements.

Statements:

I. If we are lucky then things automatically fall in place.

II. Luck follows only when we work hard.

Conclusions:

I. Hard work is the key to success.

II. If you don't work hard, luck will not follow you.

A. Only conclusion II follows.

B. Conclusion I and II both follows.

C. Neither I nor II follows.

D. Only conclusion I follows.

Ans. B.

214. P,Q,R,S and T are standing in a line. P is taller than S but shorter than Q. T is shorter than S but taller than R. Who is the second tallest of them all ?

A. T B. S

C. R D. P

Ans. D.

215. Arrange the given words in sequence in which they occur in the dictionary.

i. Foresay

ii. Foreseize

iii. Foreseeable

iv. Foresail

A. i,iii,iv,ii B. I,iii,ii,iv

C. iii,i,ii,iv D. Iv,i,iii,ii

Ans. D.

216. In a certain code language,"CAUGHT" is written as "125679" and "HEN" is written as "740". How is "TAUGHT" written in that code language ?

A. 952679 B. 925697
C. 925679 D. 952697

Ans. C.

217. In the following question, select the missing number from the given series.

49	169	196
17	28	?
100	225	144

A. 27 B. 28
C. 26 D. 25

Ans. C.

218. If "+" means "minus","x" means "divided by" ,"÷" means "Plus" and "-" means "multiplied by" then

108 x 12 + 3 – 6 ÷4 = ?

A. -10 B. -1
C. -7 D. -5

Ans. D.

219. In the following question, which one set of letters when sequently placed at the gaps in the given letter series shall complete it ?

d_c_d_cb_c_b

A. cbccd B. Cbcdc
C. cbbdc D. Cbdbc

Ans. B.

220. Raj is facing north, He cycles for 8 km, then turns towards the south-east direction to move 10 km and from there , he moves 6 kmtowards the west. In which direction/place is he from his original position ?

A. North
B. East
C. West
D. At the original position

Ans. D.

221.

A. 40, 32, 76, 98 B. 40, 32, 67, 99
C. 40, 22, 76, 97 D. 40, 32, 76, 97

Ans. D.

222. Introducing a boy, Amar says,"He is the son only daughter of my maternal grandmother,"How is the boy related to Amar?

A. Cousion B. Brother
C. Father-in-law D. Nephew

Ans. B.

223.

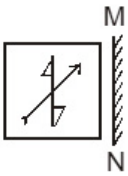

If a mirror is placed on the line MN, then which of the answer figures is the right image of the given figure ?

A. 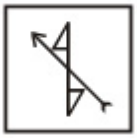 B. 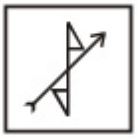

C. 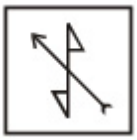 D. 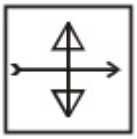

Ans. C.

224. Identify the diagram that best represents the relationship among the given classes.

Singer, Dancer, Poet

A. 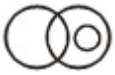 B. 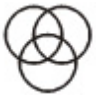

C. 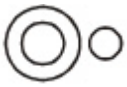 D. 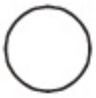

Ans. B.

225.

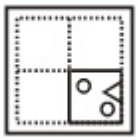

A piece of paper is folded and punched as shown below in the question figures. From the given answer figures, indicate how it will appear when opened.

A. 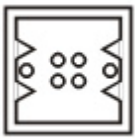 B. 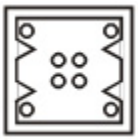

C. 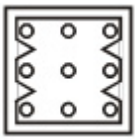 D. 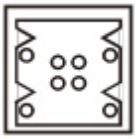

Ans. B.

226. The Red Fort (Delhi) was built by.....

A. Babur B. British
C. Shah Jahan D. Aurangzeb

Ans. C.

227. Which drug is used as a Nonsteroidal anti-inflammatory drug ?

A. Risedronate B. Diazepam
C. Folic Acid D. Ibuprofen

Ans. D.

228. Punica granatum is the scientific name of.....

A. Custard Apple B. Gulmohar
C. Silver Oak D. Pomegranate
Ans. D.
229. Between a tiger and an monkey, which of the following is different?
A. Kingdom B. Phylum
C. Order D. Class
Ans. C.
230. The modern periodic table consists of 18 groups and 7 periods. What is the atomic number of the element placed in the 1st group and the 4th period?
A. 21 B. 17
C. 19 D. 9
Ans. C.
231. Atomic number of which of the following elements is greater than that of Iodine.
A. Silver B. Bromine
C. Platinum D. Zinc
Ans. C.
232. Konkani is the official language of.....
A. Andhra Pradesh B. Arunachal Pradesh
C. West Bengal D. Goa
Ans. D.
233. In 2015, the nominal rate of interest in a country was 5.5% and the inflationrate then was 2.5%. So real rate of interest in 2015 was.....
A. 8 percent B. 2.2 percent
C. 3 percent D. 13.75 percent
Ans. C.
234. For each perfectly competitive firm in the long run
A. Price=marginal costs=average variable cost
B. Price=average profit
C. Price=marginal costs=minimum average total costs
D. Price=minimum average variable costs
Ans. C.
235. llmenite is an ore/mineral of.....
A. Titanium B. Copper
C. Lead D. Manganese
Ans. A.
236. Which dam is built on the Bhagirathi River?
A. Sardar Sarover B. Srisailam
C. Koyna D. Tehri
Ans. D.
237. Which of these is India's National Anthem?
A. Ae Mere Pyare Watan
B. Maa Tujhe Salam
C. Aisa Desh Hai Mera
D. Jana Gana Mana
Ans. D.
238. Itanagar is the capital city of.....
A. Uttarakhand B. Uttar Pradesh
C. Tripura D. Arunachal Pradesh
Ans. D.
239. Panaji is the capital city of.....
A. Himachal Pradesh B. Goa
C. Gujarat D. Madhya Pradesh
Ans. B.
240. Ghandhi ji studied Law in.....
A. India B. United Kingdom
C. South Africa D. Bhutan
Ans. B.
241. Whom did Akbar defeat in the 2nd battle of Panipat in 1556?
A. Genghis Khan
B. Nader Shah
C. Hemu Vikramaditya
D. Bajirao I
Ans. C.
242. The artificial heart was invented by.....
A. Muhammad Yunus B. Linus Yale Jr.
C. Gazi Yasargil D. Paul Wincheli
Ans. D.
243. What does the slope of a velocity time graph reperesent ?
A. Acceleration B. Distance
C. Speed D. momentum
Ans. A.
244. What is the unit of the Physical quantity :Jerk"?
A. meter second
B. meter per second cube
C. meter per second cube square
D. meter per second
Ans. B.
245. Which of the following is not considered a Democracy?
A. USA B. Norway
C. India D. China
Ans. D.
246. Speaker of the Lok Sabha serves for a maximum term of.....years.
A. 3 B. 4
C. 5 D. 7
Ans. C.
247. Which Crickter has scored highest number of runs in T20 Internationals?
A. David Warner B. Virat Kohli
C. Brendon McCullum D. Chris Gayle
Ans. C.
248. Who is the author of "The English Teacher"?
A. Aparna Sinha B. Bapsi Sidhwa

C. R.K.Narayan D. Indu Sundaresan

Ans. C.

249. Highest Civilian Honour received by Sania Mirza is.....

A. Padma Shri B. Padma Bhushan

C. Padma Vibhushan D. Bharat Ratna

Ans. B.

250. .....is a telecommunication network or computer network that extends over geographical distance.

A. Uniform Resource Locator

B. Simple Mail Transfer Protocol

C. Wide Area Network

D. Java Script

Ans. C.

251. Two cars travel from city A to city B at a speed of 30 and 48 km/h respectively. If one car takes 3 hours lesser time than the other car for the journey, then the distance between city A and city B is

A. 288 km B. 240 km

C. 360 km D. 192 km

Ans. B.

252. Simple interest on a certain sum of money for 3 years at 10% per annum is half the compound interest on Rs 6000 for 2 years at 10% per annum. The sum placed on simple interest is

A. Rs 4200 B. Rs 2100

C. Rs 1050 D. Rs 1680

Ans. B.

253. If 3 dupatta is offered free on purchase of 6 dupattas priced Rs 1200 each what is the effective discount on each dupatta ?

A. 25 percent B. 20 percent

C. 12.5 percent D. 33.33 percent

Ans. D.

254. HCF and LCM of two numbers are 11 and 825 respectively. If one number is 275 find the other number.

A. 53 B. 45

C. 33 D. 43

Ans. C.

255. If $\cos 60° - \sec 30°$=x, then the value of x is

A. 1 B. $(\sqrt{3+2)/2}$

C. $(\sqrt{3-4)/}\ 2\sqrt{3}$ D. $1\sqrt{2}$

Ans. C.

256. If $(1-\cos A)/2 = x$, then the value of x is

A. $\cos^2$(A/2) B. $\sqrt{\sin}\ (A/2)$

C. $\sqrt{\cos}\ (A/2)$ D. $\sin^2(A/2)$

Ans. D.

257. If Gaganjyot's salary is 7/6 times of Hafiz's and Sayed's is 8/7 times of Hafiz's, What is the ratio of Gaganjyot's salary to Sayed's.

A. 49:48 B. 3:4

C. 4:3 D. 48:49

Ans. C.

258. A shopkeeper by selling 20 Timex watches, earns a profit equal to the selling price of 4 Timex watches. His profit percentage is

A. 20 percent B. 25 percent

C. 40 percent D. 15 percent

Ans. B.

259. If $\cos ecA - \cot A = x$,then the value of x is

A. $\sin A/(1-\cos A)$

B. $\sqrt{[\sin A/(1+\cos A)]}$

C. $\sin A/(1+\cos A)$

D. $\sqrt{[\sin A/(1-\cos A)]}$

Ans. B.

260. If a cone of radius 10.5 cm and height 12 cm is melted and constructed into cylinder of the same radius, what will be the height of this cylinder ?

A. 8 cm B. 1.33 cm

C. 2 cm D. 4 cm

Ans. D.

261. In a class of 65 students there are 39 girls. The average weight of these girls is 60 kg and average weight of the full class is 64 kgs. What is the average weight of the boys of the class ?

A. 69 B. 66

C. 68 D. 70

Ans. D.

262. The length of the diagonal of a square is 14 cm. What is area of this square ?

A. 49 sq cm B. 196 sq cm

C. 98 sq cm D. 77 sq cm

Ans. C.

263. Find equation of the perpendicular to segment joining the points A(0,4) and B(-5,9) and passing through the point P divide segment AB in the ratio 2:3.

A. $x-y=8$ B. $x-y=-8$

C. $x+y=-8$ D. $x+y=8$

Ans. B.

264. A student multiplied a number by 4/7 instead of 7/4. What is the percentage error in the calculation ?

A. 206.25 percent B. 67.35 percent

C. 33.67 percent D. 103. 13 percent

Ans. B.

265. Painter A can paint a house in 40 days and painter B can do it in 60 days. With help

of C, they did the job in 20 days only. Then , C alone can do the job in

A. 120 days B. 20 days
C. 225 days D. 15 days
Ans. A.

266. Find the sum of the measures all the exterior angles of a decagon.

A. 720° B. 2160°
C. 360° D. 1800°
Ans. C.

267. The diagonal of a square is $10\sqrt{2}$ cm, find its perimeter ?

A. 160 cm B. 80 cm
C. 20 cm D. 40 cm
Ans. D.

268. Which of the following is correct ?

A. $(6x+y)(x-6y)=6x^2+35xy-6y^2$

B. $(6x+y)(x-6y)=6x^2-35xy-6y^2$

C. $(6x+y)(x-6y)=6x^2-37xy-6y^2$

D. $(6x+y)(x-6y)=6x^2+37xy-6y^2$

Ans. B.

269. If $a-b=-5$ and $a^2+b^2=73$, then find ab.

A. 35 B. 14
C. 50 D. 24
Ans. D.

270. The sum of a non – zero number and ten times its reciprocal is 7. Find the number.

A. 4 B. 3
C. 5 D. 6
Ans. C.

271. If $2x+2(4+3x)<2+3x>2x+x\sqrt{2}$; then x can take which of the following values ?

A. -3 C. 1
C. 0 D. -1
Ans. A.

272. Refer the below data table and answer the following Questions.

	Quantity of stock	Average Cost (Rs.)
Mobile Phones	88	12000
Cameras	69	9000
TVs	20	47000
Refrigerators	82	23000
ACs	99	23000

What is the value of the total stock (in lakh rupees)

A. 678 B. 114
C. 67.8 D. 358
Ans. C.

273. Refer the below data table and answer the following Questions.

Year	Ratio Import/Export
2011	1
2012	0.7
2013	0.8
2014	1.4
2015	1.2

If the imports in 2012 was Rs. 1100 crores and the total exports in the years 2012 and 2013 together was Rs. 5200 crores, then the imports in 2013 was ?

A. 3629 B. 1571
C. 4536 D. 2903
Ans. D.

274. Refer the below data table and answer the following Questions.

Measured on Birthday	Height of the child (in cms)
4	100
5	110
6	115
7	125
8	135
9	145
10	155
11	160
12	165
13	170
14	175
15	180
16	185

What was the increase in the height of the child from the 8th Birthday to the 15th Birthday ?

A. 50 cm B. 55 cm
C. 40 cm D. 45 cm
Ans. D.

275. Refer the below data table and answer the following Questions.

Deep Sleep	25
Dreaming	5
Light sleep	10
Extremely light sleep	5
Awake	55

Between 10pm to 6am, a fitness band records the following data, How long was the user Dreaming or was in Extremely light sleep ?

A. 0.8 hours B. 0.3 hours
C. 0.7 hours D. 1.3 hours
Ans. A.

276. In the following question, the sentence given with blank to be filled in with an appropriate word. Select the correct alternatives out of four and indicate it by selecting the appropriate option.

My husband has listed me as the ..... of his insurance policy.

A. successor B. beneficiary
C. heir D. inheritor
Ans. B.
277. In the following question, a sentence has been given in Active/Passive voice. Out of four alternatives suggested, select the one, which best expresses the same sentence in Passive/Active voice.
A. The door was being locked every night by them.
B. The door has been locked every night by them.
C. The door had been locked every night by them.
D. The door is locked every night by them.
Ans. D.
278. Select the antonym of
Vile
A. Virtuous B. coarse
C. vicious D. abject
Ans. A.
279. Improve the bracketed part of the sentence
We (should had) the confidence that we will surely succeed one day.
A. could have B. had to have
C. vicious D. abject
Ans. A.
280. In the following question, out of four alternatives, select the alternative which is the best substitute of the phrase.
To invent (something) in order to deceive.
A. to formulate B. to compose
C. to project D. to fabricate
Ans. A.
281. Select the synonym of
Nifty
A. dandy B. obnoxious
C. grody D. gross
Ans. A.
282. In the following question, out of four alternatives, select the alternative which best expresses the meaning of the idiom/phrase.
To foam at the mouth
A. to be very angry
B. to shout loudly
C. to get very week, dizzy
D. to die of poisoning
Ans. A.
283. In the following question, some part of the sentence may have errors. Find out which part of the sentence has an error and select the appropriate option. If a sentence is free from error, select 'No Error'.
Since they were all dressed up,(A)/she assumed they(B)/were going to church together.(C)/No error(D)
A. A B. B
C. C D. D
Ans. D.
284. In the following question, out of four alternatives, select the alternative which is the best substitute of the phrase.
To disorder or disarrange(someone's hair), typically by running ones's hands through it.
A. to tangle B. to crumple
C. to ruffle D. to crease
Ans. C.
285. In the following question, out of four alternatives, select the alternative which best expresses the meaning of the idiom/phrase.
Fuddy-duddy
A. An ill mannered person that one accepts willingly because he/she is a very dear friend
B. a person who is very old-fashioned and pompous
C. a shoddy work
D. a very confusing situation
Ans. B.
286. Select the word with the correct spelling.
A. rocketed B. bienial
C. actuator D. statuory
Ans. C.
287. Select the word with the correct spelling.
A. bathetick
B. promoter
C. illusive
D. saddlers
Ans. D.
288. In the following question, some part of the sentence may have errors. Find out which part of the sentence has an error and select the appropriate option. If a sentence is free from error, select 'No Error'.
In spite of (A)/her irritation, she (B)/couldn't help smile.(C)/No error(D)
A. A B. B
C. C D. D
Ans. C.
289. In the following question, sentence given with the blank is to be filled in with an appropriate word. Select the correct alternative out of the four and indicate it by selecting the appropriate option.
Since I forgot about Jeetu's birthday last week, I will send him a..... greeting today.
A. belated B. timely
C. unpunctual D. tardy
Ans. A.
290. Rearrange the parts of the sentence in correct order.

The question
P – are on the right path
Q – is whether we
R – to the goal
A. RPQ B. QRP
C. QPR D. PRQ
Ans. C.
291. Select the antonym of
To amputate
A. to server B. to fasten
C. to truncate D. to lop
Ans. B.
292. Rearrange the parts of the sentence in correct order.
Ensuring security
P – harder than hacking into a system
Q – of data, information, and
R – communication is considerably
A. RQP B. RPQ
C. PRQ D. QRP
Ans. D.
293. In the following question, a sentence has been given in Direct/Indirect speech. Out of the four alternatives suggested, select the one, which best express the same sentence in Indirect/Direct speech.
Teacher said to children ,"Have you prepared well for the finals?"
A. Teacher asked the children whether they have prepared well for the finals.
B. Teacher asked the children whether they have been preparing well for the finals.
C. Teacher asked the children if they did prepare well for the finals.
D. Teacher asked the children if they had prepared well for the finals.
Ans. D.
294. Improve the bracketed part of the sentence.
The guide's (knowledge) of the history of the monument surprised me.
A. knowing
B. familiarity
C. know how
D. no improvement
Ans. D.
295. Select the synonym of
To visualise
A. to repudiate
B. to anticipate
C. to eschew
D. to scorn
Ans. B.
296. In the following passage, some of the words have been left out. Read the passage carefully and select the correct answer for the given blank out of the four alternatives.

Going .....defections, attempts to topple governments and establish governments, it is time to ask,..... is the relationship between federalism, States, representative.....and justice ?
Justice follows only.....the wants of people who have elected representative are addressed, and when these representatives .....that their own status is derivative.

Going.....defections, attempts to topple governments and establish governments.
A. away
B. beyond
C. far
D. over
Ans. B.
297. In the following passage, some of the words have been left out. Read the passage carefully and select the correct answer for the given blank out of the four alternatives.

Going .....defections, attempts to topple governments and establish governments, it is time to ask,..... is the relationship between federalism, States, representative.....and justice ?
Justice follows only.....the wants of people who have elected representative are addressed, and when these representatives .....that their own status is derivative.

.....is the relationship between federalism
A. what
B. why
C. where
D. which
Ans. A.
298. In the following passage, some of the words have been left out. Read the passage carefully and select the correct answer for the given blank out of the four alternatives.

Going .....defections, attempts to topple governments and establish governments, it is time to ask,..... is the relationship between federalism, States, representative.....and justice ?
Justice follows only.....the wants of people who have elected representative are addressed, and when these representatives .....that their own status is derivative.

States, representative..... and justice ?
A. autocracy
B. anarchy
C. democracy
D. aristocracy
Ans. C.
299. In the following passage, some of the words have been left out. Read the passage carefully and select the correct answer for the given blank out of the four alternatives.

Going .....defections, attempts to topple governments and establish governments, it is time to ask,..... is the relationship between federalism, States, representative.....and justice ? Justice follows only.....the wants of people who have elected representative are addressed, and when these representatives .....that their own status is derivative.

Justice follows only.....the wants of wants people who have elected representatives are addressesd.
A. when
B. whether
C. as
D. then
Ans. C.
300. In the following passage, some of the words have been left out. Read the passage carefully and select the correct answer for the given blank out of the four alternatives.

Going .....defections, attempts to topple governments and establish governments, it is time to ask,..... is the relationship between federalism, States, representative.....and justice ? Justice follows only.....the wants of people who have elected representative are addressed, and when these representatives .....that their own status is derivative.

And when these representatives .....
That their own status in derivative.
A. verify
B. forget
C. diagnose
D. recognise
Ans. D.